Finding Rounding Amount

Name:

Determine a number that fills in the blank. Answers will vary.

1) _____ rounded to the nearest ten is 20.

2) _____ rounded to the nearest ten is 10.

3) _____ rounded to the nearest ten is 30.

4) _____ rounded to the nearest ten is 870.

5) _____ rounded to the nearest ten is 340.

6) _____ rounded to the nearest ten is 320.

7) _____ rounded to the nearest ten is 8,460.

8) _____ rounded to the nearest ten is 2,410.

9) _____ rounded to the nearest ten is 6,070.

10) _____ rounded to the nearest ten is 39,020.

11) _____ rounded to the nearest hundred is 900.

12) _____ rounded to the nearest hundred is 600.

13) _____ rounded to the nearest hundred is 400.

14) _____ rounded to the nearest hundred is 3,100.

15) _____ rounded to the nearest hundred is 2,600.

16) _____ rounded to the nearest hundred is 5,500.

17) _____ rounded to the nearest hundred is 48,700.

18) _____ rounded to the nearest hundred is 37,100.

19) _____ rounded to the nearest hundred is 16,500.

20) _____ rounded to the nearest hundred is 66,900.

Answers

1. _____
2. _____
3. _____
4. _____
5. _____
6. _____
7. _____
8. _____
9. _____
10. _____
11. _____
12. _____
13. _____
14. _____
15. _____
16. _____
17. _____
18. _____
19. _____
20. _____

1-10	95	90	85	80	75	70	65	60	55	50
11-20	45	40	35	30	25	20	15	10	5	0

Finding Rounding Amount

Name: **Answer Key**

Determine a number that fills in the blank. Answers will vary.

1) _____ rounded to the nearest ten is 20.

2) _____ rounded to the nearest ten is 10.

3) _____ rounded to the nearest ten is 30.

4) _____ rounded to the nearest ten is 870.

5) _____ rounded to the nearest ten is 340.

6) _____ rounded to the nearest ten is 320.

7) _____ rounded to the nearest ten is 8,460.

8) _____ rounded to the nearest ten is 2,410.

9) _____ rounded to the nearest ten is 6,070.

10) _____ rounded to the nearest ten is 39,020.

11) _____ rounded to the nearest hundred is 900.

12) _____ rounded to the nearest hundred is 600.

13) _____ rounded to the nearest hundred is 400.

14) _____ rounded to the nearest hundred is 3,100.

15) _____ rounded to the nearest hundred is 2,600.

16) _____ rounded to the nearest hundred is 5,500.

17) _____ rounded to the nearest hundred is 48,700.

18) _____ rounded to the nearest hundred is 37,100.

19) _____ rounded to the nearest hundred is 16,500.

20) _____ rounded to the nearest hundred is 66,900.

Answers

1. **15 - 24**
2. **5 - 14**
3. **25 - 34**
4. **865 - 874**
5. **335 - 344**
6. **315 - 324**
7. **8,455 - 8,464**
8. **2,405 - 2,414**
9. **6,065 - 6,074**
10. **39,015 - 39,024**
11. **850 - 949**
12. **550 - 649**
13. **350 - 449**
14. **3,050 - 3,149**
15. **2,550 - 2,649**
16. **5,450 - 5,549**
17. **48,650 - 48,749**
18. **37,050 - 37,149**
19. **16,450 - 16,549**
20. **66,850 - 66,949**

1-10	95	90	85	80	75	70	65	60	55	50
11-20	45	40	35	30	25	20	15	10	5	0

Finding Rounding Amount

Name:

Determine a number that fills in the blank. Answers will vary.

1) _____ rounded to the nearest ten is 40.

2) _____ rounded to the nearest ten is 80.

3) _____ rounded to the nearest ten is 20.

4) _____ rounded to the nearest ten is 750.

5) _____ rounded to the nearest ten is 640.

6) _____ rounded to the nearest ten is 410.

7) _____ rounded to the nearest ten is 7,580.

8) _____ rounded to the nearest ten is 4,900.

9) _____ rounded to the nearest ten is 9,260.

10) _____ rounded to the nearest ten is 92,660.

11) _____ rounded to the nearest hundred is 500.

12) _____ rounded to the nearest hundred is 700.

13) _____ rounded to the nearest hundred is 900.

14) _____ rounded to the nearest hundred is 2,500.

15) _____ rounded to the nearest hundred is 3,700.

16) _____ rounded to the nearest hundred is 4,500.

17) _____ rounded to the nearest hundred is 38,200.

18) _____ rounded to the nearest hundred is 10,200.

19) _____ rounded to the nearest hundred is 98,300.

20) _____ rounded to the nearest hundred is 96,100.

Answers

1. _____
2. _____
3. _____
4. _____
5. _____
6. _____
7. _____
8. _____
9. _____
10. _____
11. _____
12. _____
13. _____
14. _____
15. _____
16. _____
17. _____
18. _____
19. _____
20. _____

1-10	95	90	85	80	75	70	65	60	55	50
11-20	45	40	35	30	25	20	15	10	5	0

Finding Rounding Amount

Name: **Answer Key**

Determine a number that fills in the blank. Answers will vary.

1) _____ rounded to the nearest ten is 40.

2) _____ rounded to the nearest ten is 80.

3) _____ rounded to the nearest ten is 20.

4) _____ rounded to the nearest ten is 750.

5) _____ rounded to the nearest ten is 640.

6) _____ rounded to the nearest ten is 410.

7) _____ rounded to the nearest ten is 7,580.

8) _____ rounded to the nearest ten is 4,900.

9) _____ rounded to the nearest ten is 9,260.

10) _____ rounded to the nearest ten is 92,660.

11) _____ rounded to the nearest hundred is 500.

12) _____ rounded to the nearest hundred is 700.

13) _____ rounded to the nearest hundred is 900.

14) _____ rounded to the nearest hundred is 2,500.

15) _____ rounded to the nearest hundred is 3,700.

16) _____ rounded to the nearest hundred is 4,500.

17) _____ rounded to the nearest hundred is 38,200.

18) _____ rounded to the nearest hundred is 10,200.

19) _____ rounded to the nearest hundred is 98,300.

20) _____ rounded to the nearest hundred is 96,100.

Answers

1. **35 - 44**
2. **75 - 84**
3. **15 - 24**
4. **745 - 754**
5. **635 - 644**
6. **405 - 414**
7. **7,575 - 7,584**
8. **4,895 - 4,904**
9. **9,255 - 9,264**
10. **92,655 - 92,664**
11. **450 - 549**
12. **650 - 749**
13. **850 - 949**
14. **2,450 - 2,549**
15. **3,650 - 3,749**
16. **4,450 - 4,549**
17. **38,150 - 38,249**
18. **10,150 - 10,249**
19. **98,250 - 98,349**
20. **96,050 - 96,149**

1-10	95	90	85	80	75	70	65	60	55	50
11-20	45	40	35	30	25	20	15	10	5	0

Finding Rounding Amount

Name:

Determine a number that fills in the blank. Answers will vary.

1) _____ rounded to the nearest ten is 20.

2) _____ rounded to the nearest ten is 10.

3) _____ rounded to the nearest ten is 70.

4) _____ rounded to the nearest ten is 310.

5) _____ rounded to the nearest ten is 290.

6) _____ rounded to the nearest ten is 400.

7) _____ rounded to the nearest ten is 7,660.

8) _____ rounded to the nearest ten is 9,600.

9) _____ rounded to the nearest ten is 1,160.

10) _____ rounded to the nearest ten is 34,320.

11) _____ rounded to the nearest hundred is 800.

12) _____ rounded to the nearest hundred is 100.

13) _____ rounded to the nearest hundred is 700.

14) _____ rounded to the nearest hundred is 7,000.

15) _____ rounded to the nearest hundred is 5,000.

16) _____ rounded to the nearest hundred is 8,500.

17) _____ rounded to the nearest hundred is 79,900.

18) _____ rounded to the nearest hundred is 68,600.

19) _____ rounded to the nearest hundred is 56,100.

20) _____ rounded to the nearest hundred is 19,100.

Answers

1. _____
2. _____
3. _____
4. _____
5. _____
6. _____
7. _____
8. _____
9. _____
10. _____
11. _____
12. _____
13. _____
14. _____
15. _____
16. _____
17. _____
18. _____
19. _____
20. _____

1-10	95	90	85	80	75	70	65	60	55	50
11-20	45	40	35	30	25	20	15	10	5	0

Finding Rounding Amount

Name: **Answer Key**

Determine a number that fills in the blank. Answers will vary.

1) _____ rounded to the nearest ten is 20.

2) _____ rounded to the nearest ten is 10.

3) _____ rounded to the nearest ten is 70.

4) _____ rounded to the nearest ten is 310.

5) _____ rounded to the nearest ten is 290.

6) _____ rounded to the nearest ten is 400.

7) _____ rounded to the nearest ten is 7,660.

8) _____ rounded to the nearest ten is 9,600.

9) _____ rounded to the nearest ten is 1,160.

10) _____ rounded to the nearest ten is 34,320.

11) _____ rounded to the nearest hundred is 800.

12) _____ rounded to the nearest hundred is 100.

13) _____ rounded to the nearest hundred is 700.

14) _____ rounded to the nearest hundred is 7,000.

15) _____ rounded to the nearest hundred is 5,000.

16) _____ rounded to the nearest hundred is 8,500.

17) _____ rounded to the nearest hundred is 79,900.

18) _____ rounded to the nearest hundred is 68,600.

19) _____ rounded to the nearest hundred is 56,100.

20) _____ rounded to the nearest hundred is 19,100.

Answers

1. **15 - 24**
2. **5 - 14**
3. **65 - 74**
4. **305 - 314**
5. **285 - 294**
6. **395 - 404**
7. **7,655 - 7,664**
8. **9,595 - 9,604**
9. **1,155 - 1,164**
10. **34,315 - 34,324**
11. **750 - 849**
12. **50 - 149**
13. **650 - 749**
14. **6,950 - 7,049**
15. **4,950 - 5,049**
16. **8,450 - 8,549**
17. **79,850 - 79,949**
18. **68,550 - 68,649**
19. **56,050 - 56,149**
20. **19,050 - 19,149**

1-10	95	90	85	80	75	70	65	60	55	50
11-20	45	40	35	30	25	20	15	10	5	0

Finding Rounding Amount

Name:

Determine a number that fills in the blank. Answers will vary.

1) _____ rounded to the nearest ten is 30.

2) _____ rounded to the nearest ten is 90.

3) _____ rounded to the nearest ten is 60.

4) _____ rounded to the nearest ten is 180.

5) _____ rounded to the nearest ten is 420.

6) _____ rounded to the nearest ten is 970.

7) _____ rounded to the nearest ten is 8,270.

8) _____ rounded to the nearest ten is 4,430.

9) _____ rounded to the nearest ten is 7,470.

10) _____ rounded to the nearest ten is 32,080.

11) _____ rounded to the nearest hundred is 700.

12) _____ rounded to the nearest hundred is 100.

13) _____ rounded to the nearest hundred is 300.

14) _____ rounded to the nearest hundred is 6,500.

15) _____ rounded to the nearest hundred is 3,800.

16) _____ rounded to the nearest hundred is 8,400.

17) _____ rounded to the nearest hundred is 10,000.

18) _____ rounded to the nearest hundred is 19,500.

19) _____ rounded to the nearest hundred is 22,100.

20) _____ rounded to the nearest hundred is 88,200.

Answers

1. _____
2. _____
3. _____
4. _____
5. _____
6. _____
7. _____
8. _____
9. _____
10. _____
11. _____
12. _____
13. _____
14. _____
15. _____
16. _____
17. _____
18. _____
19. _____
20. _____

1-10	95	90	85	80	75	70	65	60	55	50
11-20	45	40	35	30	25	20	15	10	5	0

Finding Rounding Amount

Name: **Answer Key**

Determine a number that fills in the blank. Answers will vary.

1) _____ rounded to the nearest ten is 30.

2) _____ rounded to the nearest ten is 90.

3) _____ rounded to the nearest ten is 60.

4) _____ rounded to the nearest ten is 180.

5) _____ rounded to the nearest ten is 420.

6) _____ rounded to the nearest ten is 970.

7) _____ rounded to the nearest ten is 8,270.

8) _____ rounded to the nearest ten is 4,430.

9) _____ rounded to the nearest ten is 7,470.

10) _____ rounded to the nearest ten is 32,080.

11) _____ rounded to the nearest hundred is 700.

12) _____ rounded to the nearest hundred is 100.

13) _____ rounded to the nearest hundred is 300.

14) _____ rounded to the nearest hundred is 6,500.

15) _____ rounded to the nearest hundred is 3,800.

16) _____ rounded to the nearest hundred is 8,400.

17) _____ rounded to the nearest hundred is 10,000.

18) _____ rounded to the nearest hundred is 19,500.

19) _____ rounded to the nearest hundred is 22,100.

20) _____ rounded to the nearest hundred is 88,200.

Answers

1. **25 - 34**
2. **85 - 94**
3. **55 - 64**
4. **175 - 184**
5. **415 - 424**
6. **965 - 974**
7. **8,265 - 8,274**
8. **4,425 - 4,434**
9. **7,465 - 7,474**
10. **32,075 - 32,084**
11. **650 - 749**
12. **50 - 149**
13. **250 - 349**
14. **6,450 - 6,549**
15. **3,750 - 3,849**
16. **8,350 - 8,449**
17. **9,950 - 10,049**
18. **19,450 - 19,549**
19. **22,050 - 22,149**
20. **88,150 - 88,249**

1-10	95	90	85	80	75	70	65	60	55	50
11-20	45	40	35	30	25	20	15	10	5	0

Finding Rounding Amount

Name:

Determine a number that fills in the blank. Answers will vary.

1) _____ rounded to the nearest ten is 10.

2) _____ rounded to the nearest ten is 70.

3) _____ rounded to the nearest ten is 40.

4) _____ rounded to the nearest ten is 150.

5) _____ rounded to the nearest ten is 930.

6) _____ rounded to the nearest ten is 230.

7) _____ rounded to the nearest ten is 6,410.

8) _____ rounded to the nearest ten is 2,080.

9) _____ rounded to the nearest ten is 6,450.

10) _____ rounded to the nearest ten is 40,460.

11) _____ rounded to the nearest hundred is 200.

12) _____ rounded to the nearest hundred is 900.

13) _____ rounded to the nearest hundred is 600.

14) _____ rounded to the nearest hundred is 2,200.

15) _____ rounded to the nearest hundred is 2,300.

16) _____ rounded to the nearest hundred is 2,400.

17) _____ rounded to the nearest hundred is 23,100.

18) _____ rounded to the nearest hundred is 68,700.

19) _____ rounded to the nearest hundred is 35,800.

20) _____ rounded to the nearest hundred is 78,200.

Answers

1. _____
2. _____
3. _____
4. _____
5. _____
6. _____
7. _____
8. _____
9. _____
10. _____
11. _____
12. _____
13. _____
14. _____
15. _____
16. _____
17. _____
18. _____
19. _____
20. _____

1-10	95	90	85	80	75	70	65	60	55	50
11-20	45	40	35	30	25	20	15	10	5	0

Finding Rounding Amount

Name: **Answer Key**

Determine a number that fills in the blank. Answers will vary.

1) _____ rounded to the nearest ten is 10.

2) _____ rounded to the nearest ten is 70.

3) _____ rounded to the nearest ten is 40.

4) _____ rounded to the nearest ten is 150.

5) _____ rounded to the nearest ten is 930.

6) _____ rounded to the nearest ten is 230.

7) _____ rounded to the nearest ten is 6,410.

8) _____ rounded to the nearest ten is 2,080.

9) _____ rounded to the nearest ten is 6,450.

10) _____ rounded to the nearest ten is 40,460.

11) _____ rounded to the nearest hundred is 200.

12) _____ rounded to the nearest hundred is 900.

13) _____ rounded to the nearest hundred is 600.

14) _____ rounded to the nearest hundred is 2,200.

15) _____ rounded to the nearest hundred is 2,300.

16) _____ rounded to the nearest hundred is 2,400.

17) _____ rounded to the nearest hundred is 23,100.

18) _____ rounded to the nearest hundred is 68,700.

19) _____ rounded to the nearest hundred is 35,800.

20) _____ rounded to the nearest hundred is 78,200.

Answers

1. **5 - 14**
2. **65 - 74**
3. **35 - 44**
4. **145 - 154**
5. **925 - 934**
6. **225 - 234**
7. **6,405 - 6,414**
8. **2,075 - 2,084**
9. **6,445 - 6,454**
10. **40,455 - 40,464**
11. **150 - 249**
12. **850 - 949**
13. **550 - 649**
14. **2,150 - 2,249**
15. **2,250 - 2,349**
16. **2,350 - 2,449**
17. **23,050 - 23,149**
18. **68,650 - 68,749**
19. **35,750 - 35,849**
20. **78,150 - 78,249**

1-10	95	90	85	80	75	70	65	60	55	50
11-20	45	40	35	30	25	20	15	10	5	0

Finding Rounding Amount

Name:

Determine a number that fills in the blank. Answers will vary.

1) _____ rounded to the nearest ten is 30.

2) _____ rounded to the nearest ten is 60.

3) _____ rounded to the nearest ten is 50.

4) _____ rounded to the nearest ten is 570.

5) _____ rounded to the nearest ten is 340.

6) _____ rounded to the nearest ten is 220.

7) _____ rounded to the nearest ten is 5,810.

8) _____ rounded to the nearest ten is 9,520.

9) _____ rounded to the nearest ten is 3,980.

10) _____ rounded to the nearest ten is 63,520.

11) _____ rounded to the nearest hundred is 700.

12) _____ rounded to the nearest hundred is 300.

13) _____ rounded to the nearest hundred is 200.

14) _____ rounded to the nearest hundred is 6,000.

15) _____ rounded to the nearest hundred is 5,800.

16) _____ rounded to the nearest hundred is 7,200.

17) _____ rounded to the nearest hundred is 80,100.

18) _____ rounded to the nearest hundred is 84,000.

19) _____ rounded to the nearest hundred is 86,600.

20) _____ rounded to the nearest hundred is 95,300.

Answers

1. _____
2. _____
3. _____
4. _____
5. _____
6. _____
7. _____
8. _____
9. _____
10. _____
11. _____
12. _____
13. _____
14. _____
15. _____
16. _____
17. _____
18. _____
19. _____
20. _____

1-10	95	90	85	80	75	70	65	60	55	50
11-20	45	40	35	30	25	20	15	10	5	0

Finding Rounding Amount

Name: **Answer Key**

Determine a number that fills in the blank. Answers will vary.

1) _____ rounded to the nearest ten is 30.

2) _____ rounded to the nearest ten is 60.

3) _____ rounded to the nearest ten is 50.

4) _____ rounded to the nearest ten is 570.

5) _____ rounded to the nearest ten is 340.

6) _____ rounded to the nearest ten is 220.

7) _____ rounded to the nearest ten is 5,810.

8) _____ rounded to the nearest ten is 9,520.

9) _____ rounded to the nearest ten is 3,980.

10) _____ rounded to the nearest ten is 63,520.

11) _____ rounded to the nearest hundred is 700.

12) _____ rounded to the nearest hundred is 300.

13) _____ rounded to the nearest hundred is 200.

14) _____ rounded to the nearest hundred is 6,000.

15) _____ rounded to the nearest hundred is 5,800.

16) _____ rounded to the nearest hundred is 7,200.

17) _____ rounded to the nearest hundred is 80,100.

18) _____ rounded to the nearest hundred is 84,000.

19) _____ rounded to the nearest hundred is 86,600.

20) _____ rounded to the nearest hundred is 95,300.

Answers

1. **25 - 34**
2. **55 - 64**
3. **45 - 54**
4. **565 - 574**
5. **335 - 344**
6. **215 - 224**
7. **5,805 - 5,814**
8. **9,515 - 9,524**
9. **3,975 - 3,984**
10. **63,515 - 63,524**
11. **650 - 749**
12. **250 - 349**
13. **150 - 249**
14. **5,950 - 6,049**
15. **5,750 - 5,849**
16. **7,150 - 7,249**
17. **80,050 - 80,149**
18. **83,950 - 84,049**
19. **86,550 - 86,649**
20. **95,250 - 95,349**

1-10	95	90	85	80	75	70	65	60	55	50
11-20	45	40	35	30	25	20	15	10	5	0

Finding Rounding Amount

Name:

Determine a number that fills in the blank. Answers will vary.

1) _____ rounded to the nearest ten is 60.

2) _____ rounded to the nearest ten is 40.

3) _____ rounded to the nearest ten is 50.

4) _____ rounded to the nearest ten is 520.

5) _____ rounded to the nearest ten is 630.

6) _____ rounded to the nearest ten is 530.

7) _____ rounded to the nearest ten is 6,310.

8) _____ rounded to the nearest ten is 4,970.

9) _____ rounded to the nearest ten is 6,240.

10) _____ rounded to the nearest ten is 94,520.

11) _____ rounded to the nearest hundred is 500.

12) _____ rounded to the nearest hundred is 700.

13) _____ rounded to the nearest hundred is 600.

14) _____ rounded to the nearest hundred is 3,300.

15) _____ rounded to the nearest hundred is 5,400.

16) _____ rounded to the nearest hundred is 8,300.

17) _____ rounded to the nearest hundred is 10,300.

18) _____ rounded to the nearest hundred is 23,500.

19) _____ rounded to the nearest hundred is 57,800.

20) _____ rounded to the nearest hundred is 29,000.

Answers

1. _____
2. _____
3. _____
4. _____
5. _____
6. _____
7. _____
8. _____
9. _____
10. _____
11. _____
12. _____
13. _____
14. _____
15. _____
16. _____
17. _____
18. _____
19. _____
20. _____

1-10	95	90	85	80	75	70	65	60	55	50
11-20	45	40	35	30	25	20	15	10	5	0

Finding Rounding Amount

Name: **Answer Key**

Determine a number that fills in the blank. Answers will vary.

1) _____ rounded to the nearest ten is 60.

2) _____ rounded to the nearest ten is 40.

3) _____ rounded to the nearest ten is 50.

4) _____ rounded to the nearest ten is 520.

5) _____ rounded to the nearest ten is 630.

6) _____ rounded to the nearest ten is 530.

7) _____ rounded to the nearest ten is 6,310.

8) _____ rounded to the nearest ten is 4,970.

9) _____ rounded to the nearest ten is 6,240.

10) _____ rounded to the nearest ten is 94,520.

11) _____ rounded to the nearest hundred is 500.

12) _____ rounded to the nearest hundred is 700.

13) _____ rounded to the nearest hundred is 600.

14) _____ rounded to the nearest hundred is 3,300.

15) _____ rounded to the nearest hundred is 5,400.

16) _____ rounded to the nearest hundred is 8,300.

17) _____ rounded to the nearest hundred is 10,300.

18) _____ rounded to the nearest hundred is 23,500.

19) _____ rounded to the nearest hundred is 57,800.

20) _____ rounded to the nearest hundred is 29,000.

Answers

1. **55 - 64**
2. **35 - 44**
3. **45 - 54**
4. **515 - 524**
5. **625 - 634**
6. **525 - 534**
7. **6,305 - 6,314**
8. **4,965 - 4,974**
9. **6,235 - 6,244**
10. **94,515 - 94,524**
11. **450 - 549**
12. **650 - 749**
13. **550 - 649**
14. **3,250 - 3,349**
15. **5,350 - 5,449**
16. **8,250 - 8,349**
17. **10,250 - 10,349**
18. **23,450 - 23,549**
19. **57,750 - 57,849**
20. **28,950 - 29,049**

1-10	95	90	85	80	75	70	65	60	55	50
11-20	45	40	35	30	25	20	15	10	5	0

Finding Rounding Amount

Name:

Determine a number that fills in the blank. Answers will vary.

1) _____ rounded to the nearest ten is 10.

2) _____ rounded to the nearest ten is 40.

3) _____ rounded to the nearest ten is 20.

4) _____ rounded to the nearest ten is 180.

5) _____ rounded to the nearest ten is 910.

6) _____ rounded to the nearest ten is 870.

7) _____ rounded to the nearest ten is 4,160.

8) _____ rounded to the nearest ten is 1,460.

9) _____ rounded to the nearest ten is 7,330.

10) _____ rounded to the nearest ten is 14,610.

11) _____ rounded to the nearest hundred is 100.

12) _____ rounded to the nearest hundred is 200.

13) _____ rounded to the nearest hundred is 800.

14) _____ rounded to the nearest hundred is 8,400.

15) _____ rounded to the nearest hundred is 3,700.

16) _____ rounded to the nearest hundred is 3,800.

17) _____ rounded to the nearest hundred is 51,500.

18) _____ rounded to the nearest hundred is 82,200.

19) _____ rounded to the nearest hundred is 60,600.

20) _____ rounded to the nearest hundred is 96,800.

Answers

1. _____
2. _____
3. _____
4. _____
5. _____
6. _____
7. _____
8. _____
9. _____
10. _____
11. _____
12. _____
13. _____
14. _____
15. _____
16. _____
17. _____
18. _____
19. _____
20. _____

1-10	95	90	85	80	75	70	65	60	55	50
11-20	45	40	35	30	25	20	15	10	5	0

Finding Rounding Amount

Name: **Answer Key**

Determine a number that fills in the blank. Answers will vary.

1) _____ rounded to the nearest ten is 10.

2) _____ rounded to the nearest ten is 40.

3) _____ rounded to the nearest ten is 20.

4) _____ rounded to the nearest ten is 180.

5) _____ rounded to the nearest ten is 910.

6) _____ rounded to the nearest ten is 870.

7) _____ rounded to the nearest ten is 4,160.

8) _____ rounded to the nearest ten is 1,460.

9) _____ rounded to the nearest ten is 7,330.

10) _____ rounded to the nearest ten is 14,610.

11) _____ rounded to the nearest hundred is 100.

12) _____ rounded to the nearest hundred is 200.

13) _____ rounded to the nearest hundred is 800.

14) _____ rounded to the nearest hundred is 8,400.

15) _____ rounded to the nearest hundred is 3,700.

16) _____ rounded to the nearest hundred is 3,800.

17) _____ rounded to the nearest hundred is 51,500.

18) _____ rounded to the nearest hundred is 82,200.

19) _____ rounded to the nearest hundred is 60,600.

20) _____ rounded to the nearest hundred is 96,800.

Answers

1. **5 - 14**
2. **35 - 44**
3. **15 - 24**
4. **175 - 184**
5. **905 - 914**
6. **865 - 874**
7. **4,155 - 4,164**
8. **1,455 - 1,464**
9. **7,325 - 7,334**
10. **14,605 - 14,614**
11. **50 - 149**
12. **150 - 249**
13. **750 - 849**
14. **8,350 - 8,449**
15. **3,650 - 3,749**
16. **3,750 - 3,849**
17. **51,450 - 51,549**
18. **82,150 - 82,249**
19. **60,550 - 60,649**
20. **96,750 - 96,849**

1-10	95	90	85	80	75	70	65	60	55	50
11-20	45	40	35	30	25	20	15	10	5	0

Finding Rounding Amount

Name:

Determine a number that fills in the blank. Answers will vary.

1) _____ rounded to the nearest ten is 30.

2) _____ rounded to the nearest ten is 20.

3) _____ rounded to the nearest ten is 40.

4) _____ rounded to the nearest ten is 730.

5) _____ rounded to the nearest ten is 840.

6) _____ rounded to the nearest ten is 350.

7) _____ rounded to the nearest ten is 9,790.

8) _____ rounded to the nearest ten is 1,180.

9) _____ rounded to the nearest ten is 1,060.

10) _____ rounded to the nearest ten is 58,820.

11) _____ rounded to the nearest hundred is 300.

12) _____ rounded to the nearest hundred is 600.

13) _____ rounded to the nearest hundred is 200.

14) _____ rounded to the nearest hundred is 2,500.

15) _____ rounded to the nearest hundred is 3,100.

16) _____ rounded to the nearest hundred is 6,800.

17) _____ rounded to the nearest hundred is 30,200.

18) _____ rounded to the nearest hundred is 63,400.

19) _____ rounded to the nearest hundred is 62,000.

20) _____ rounded to the nearest hundred is 18,600.

Answers

1. _____
2. _____
3. _____
4. _____
5. _____
6. _____
7. _____
8. _____
9. _____
10. _____
11. _____
12. _____
13. _____
14. _____
15. _____
16. _____
17. _____
18. _____
19. _____
20. _____

1-10	95	90	85	80	75	70	65	60	55	50
11-20	45	40	35	30	25	20	15	10	5	0

Finding Rounding Amount

Name: **Answer Key**

Determine a number that fills in the blank. Answers will vary.

1) _____ rounded to the nearest ten is 30.

2) _____ rounded to the nearest ten is 20.

3) _____ rounded to the nearest ten is 40.

4) _____ rounded to the nearest ten is 730.

5) _____ rounded to the nearest ten is 840.

6) _____ rounded to the nearest ten is 350.

7) _____ rounded to the nearest ten is 9,790.

8) _____ rounded to the nearest ten is 1,180.

9) _____ rounded to the nearest ten is 1,060.

10) _____ rounded to the nearest ten is 58,820.

11) _____ rounded to the nearest hundred is 300.

12) _____ rounded to the nearest hundred is 600.

13) _____ rounded to the nearest hundred is 200.

14) _____ rounded to the nearest hundred is 2,500.

15) _____ rounded to the nearest hundred is 3,100.

16) _____ rounded to the nearest hundred is 6,800.

17) _____ rounded to the nearest hundred is 30,200.

18) _____ rounded to the nearest hundred is 63,400.

19) _____ rounded to the nearest hundred is 62,000.

20) _____ rounded to the nearest hundred is 18,600.

Answers

1. **25 - 34**
2. **15 - 24**
3. **35 - 44**
4. **725 - 734**
5. **835 - 844**
6. **345 - 354**
7. **9,785 - 9,794**
8. **1,175 - 1,184**
9. **1,055 - 1,064**
10. **58,815 - 58,824**
11. **250 - 349**
12. **550 - 649**
13. **150 - 249**
14. **2,450 - 2,549**
15. **3,050 - 3,149**
16. **6,750 - 6,849**
17. **30,150 - 30,249**
18. **63,350 - 63,449**
19. **61,950 - 62,049**
20. **18,550 - 18,649**

1-10	95	90	85	80	75	70	65	60	55	50
11-20	45	40	35	30	25	20	15	10	5	0

Finding Rounding Amount

Name:

Determine a number that fills in the blank. Answers will vary.

1) _____ rounded to the nearest ten is 90.

2) _____ rounded to the nearest ten is 80.

3) _____ rounded to the nearest ten is 50.

4) _____ rounded to the nearest ten is 920.

5) _____ rounded to the nearest ten is 330.

6) _____ rounded to the nearest ten is 620.

7) _____ rounded to the nearest ten is 5,500.

8) _____ rounded to the nearest ten is 1,260.

9) _____ rounded to the nearest ten is 4,490.

10) _____ rounded to the nearest ten is 55,780.

11) _____ rounded to the nearest hundred is 700.

12) _____ rounded to the nearest hundred is 600.

13) _____ rounded to the nearest hundred is 200.

14) _____ rounded to the nearest hundred is 3,700.

15) _____ rounded to the nearest hundred is 2,500.

16) _____ rounded to the nearest hundred is 7,200.

17) _____ rounded to the nearest hundred is 28,600.

18) _____ rounded to the nearest hundred is 72,100.

19) _____ rounded to the nearest hundred is 44,000.

20) _____ rounded to the nearest hundred is 41,900.

Answers

1. _____
2. _____
3. _____
4. _____
5. _____
6. _____
7. _____
8. _____
9. _____
10. _____
11. _____
12. _____
13. _____
14. _____
15. _____
16. _____
17. _____
18. _____
19. _____
20. _____

1-10	95	90	85	80	75	70	65	60	55	50
11-20	45	40	35	30	25	20	15	10	5	0

Finding Rounding Amount

Name: **Answer Key**

Determine a number that fills in the blank. Answers will vary.

1) _____ rounded to the nearest ten is 90.

2) _____ rounded to the nearest ten is 80.

3) _____ rounded to the nearest ten is 50.

4) _____ rounded to the nearest ten is 920.

5) _____ rounded to the nearest ten is 330.

6) _____ rounded to the nearest ten is 620.

7) _____ rounded to the nearest ten is 5,500.

8) _____ rounded to the nearest ten is 1,260.

9) _____ rounded to the nearest ten is 4,490.

10) _____ rounded to the nearest ten is 55,780.

11) _____ rounded to the nearest hundred is 700.

12) _____ rounded to the nearest hundred is 600.

13) _____ rounded to the nearest hundred is 200.

14) _____ rounded to the nearest hundred is 3,700.

15) _____ rounded to the nearest hundred is 2,500.

16) _____ rounded to the nearest hundred is 7,200.

17) _____ rounded to the nearest hundred is 28,600.

18) _____ rounded to the nearest hundred is 72,100.

19) _____ rounded to the nearest hundred is 44,000.

20) _____ rounded to the nearest hundred is 41,900.

Answers

1. **85 - 94**
2. **75 - 84**
3. **45 - 54**
4. **915 - 924**
5. **325 - 334**
6. **615 - 624**
7. **5,495 - 5,504**
8. **1,255 - 1,264**
9. **4,485 - 4,494**
10. **55,775 - 55,784**
11. **650 - 749**
12. **550 - 649**
13. **150 - 249**
14. **3,650 - 3,749**
15. **2,450 - 2,549**
16. **7,150 - 7,249**
17. **28,550 - 28,649**
18. **72,050 - 72,149**
19. **43,950 - 44,049**
20. **41,850 - 41,949**

1-10	95	90	85	80	75	70	65	60	55	50
11-20	45	40	35	30	25	20	15	10	5	0